**Name:** _____

**Class:** _____ **Date:** _____

**1** **75 + 24 + 32 + 18 =** ☐

**2** a) **415 – 368 =** ☐

b) Check your answer with addition: **368 +** ☐ **= 415**

**3** $4 \times 58 =$ ☐

**4** a) $\frac{1}{10}$ of 50 is ☐.

b) $\frac{1}{10}$ of 350 is ☐.

**Choose a mental or written method to work out the answers to these additions.**

**5** $240 + 110 + 230 =$ ☐

**6** 238 + 142 + 257 = ☐

**Choose a mental or written method to work out the answers to these subtractions.**

**7** 500 – 104 = ☐

**8** 513 – 467 = ☐

**9** £10 – £4·68 = ☐

**10**

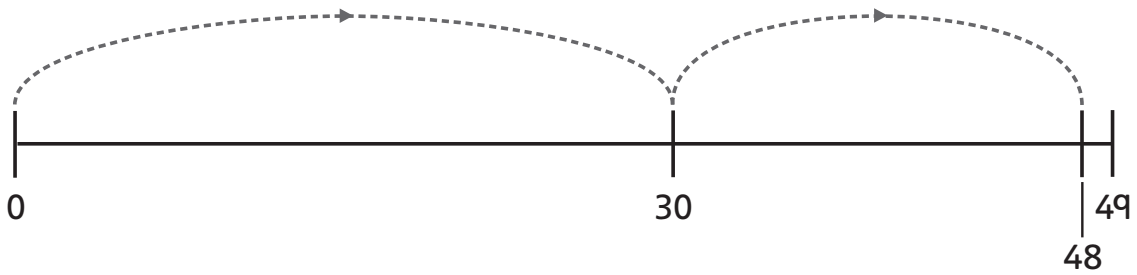

49 ÷ 3 = ☐ r ☐

**For teacher use**

| | |
|---|---|
| Your mark | _____ out of 10 |
| What went well | |
| How to improve | |